Kindergarten: Telling Time

What time is it?

Read the time from the digital clocks.

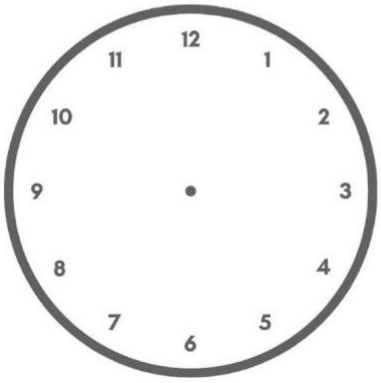

Can you set the correct time on the analog clocks by drawing the correct hands?

2:30

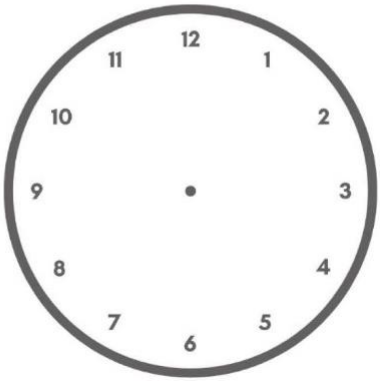

8:00

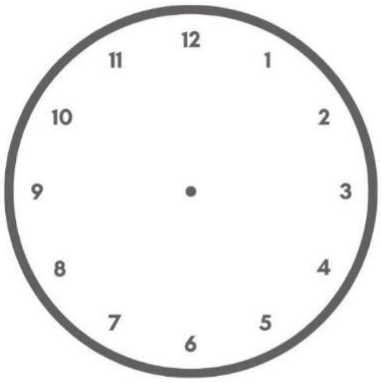

12:15

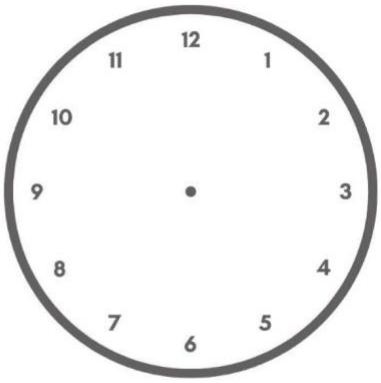

6:00

Kindergarten: Telling Time

What time is it?

Read the time from the digital clocks.

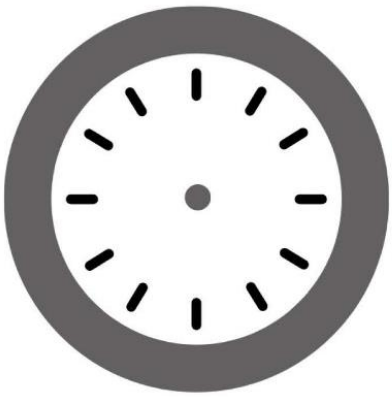

Can you set the correct time on the analog clocks by drawing the correct hands?

1:00

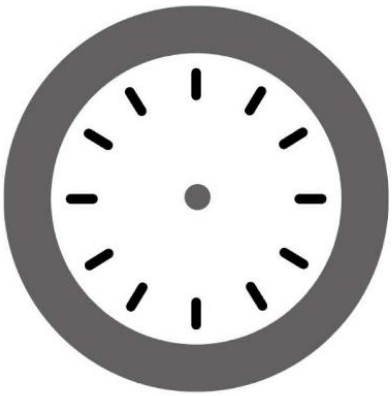

4:45

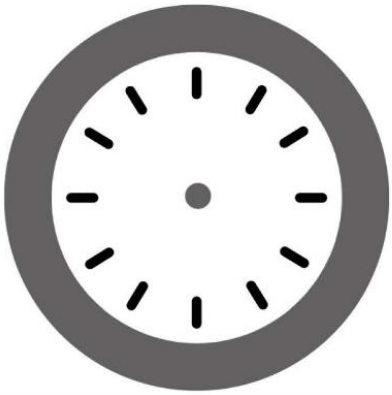

11:30

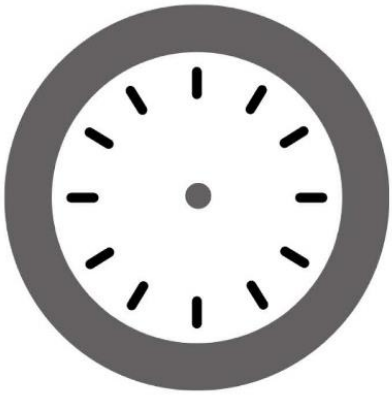

12:30

Kindergarten: Telling Time

OH, LOOK AT THE TIME!

Write the correct analog time underneath clock. The first one has been done for you.

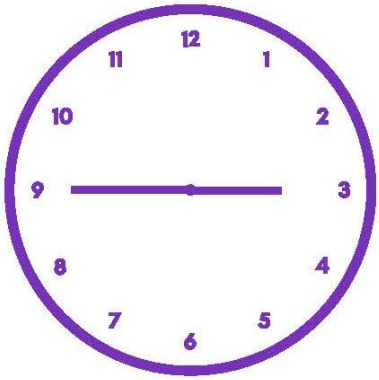

Quarter to 3

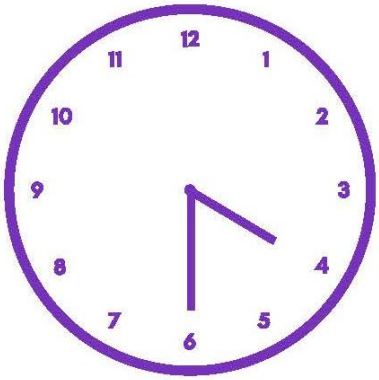

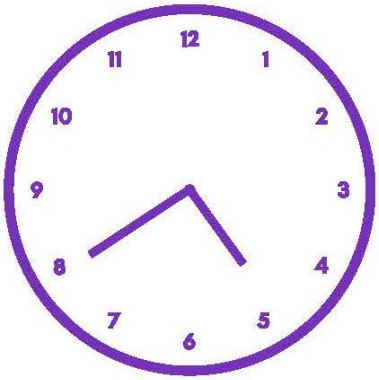

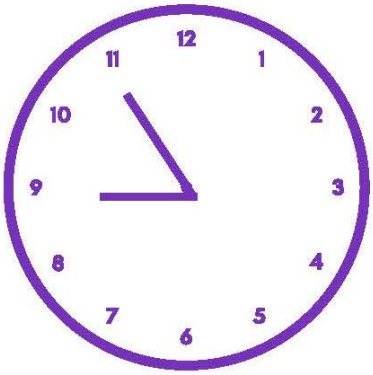

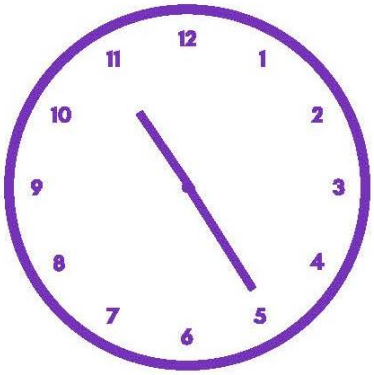

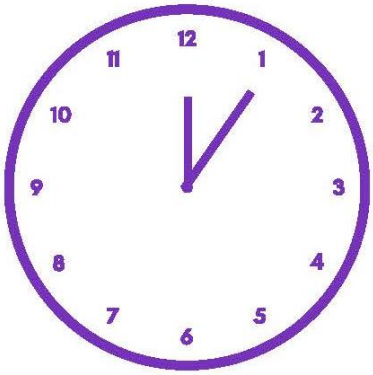

Mr Greg's English Cloud

Kindergarten: Telling Time

OH, LOOK AT THE TIME!

Write the correct analog time underneath clock. The first one has been done for you.

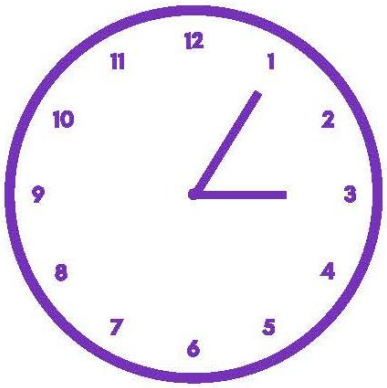

5 Past 3

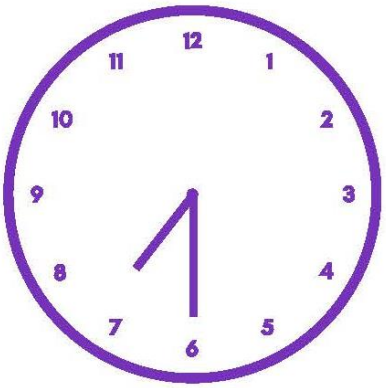

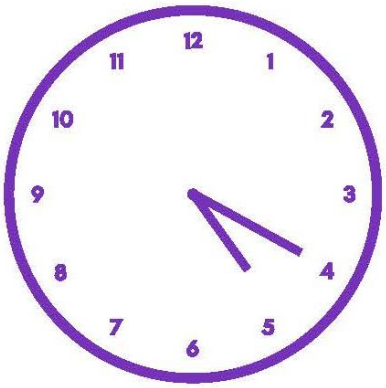

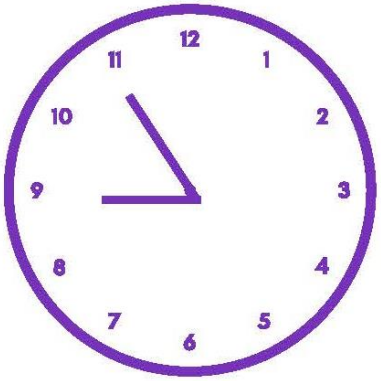

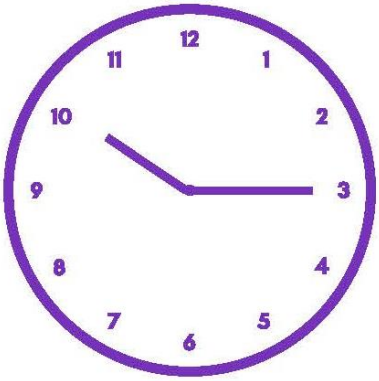

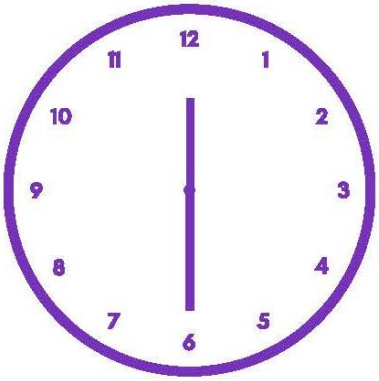